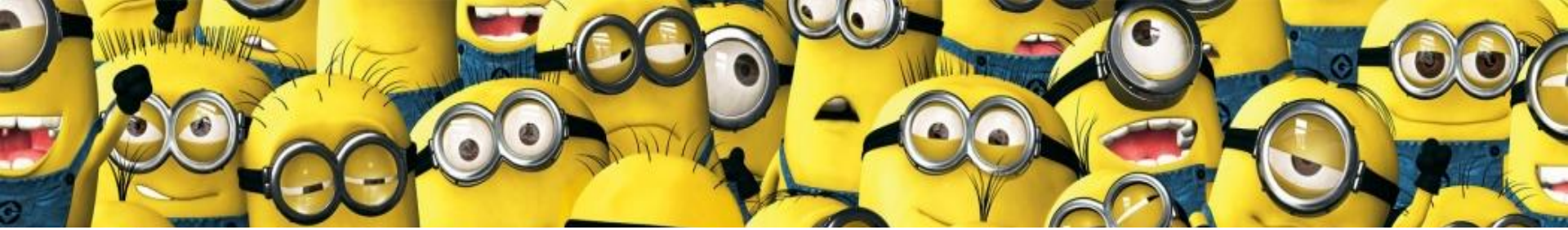

Whole, Halves & Quarters

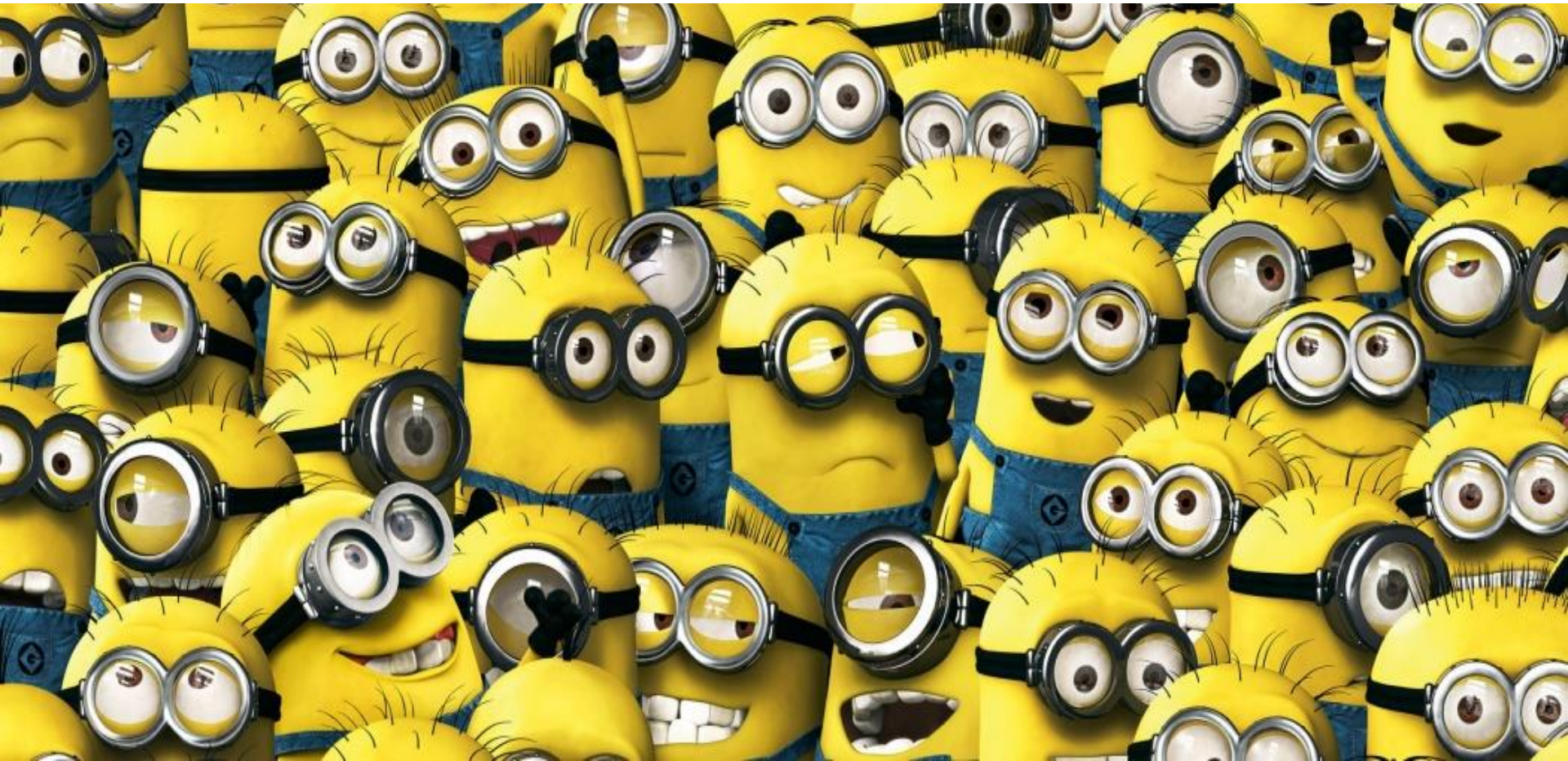

Before we start, Let's do our MENTAL STARTER!

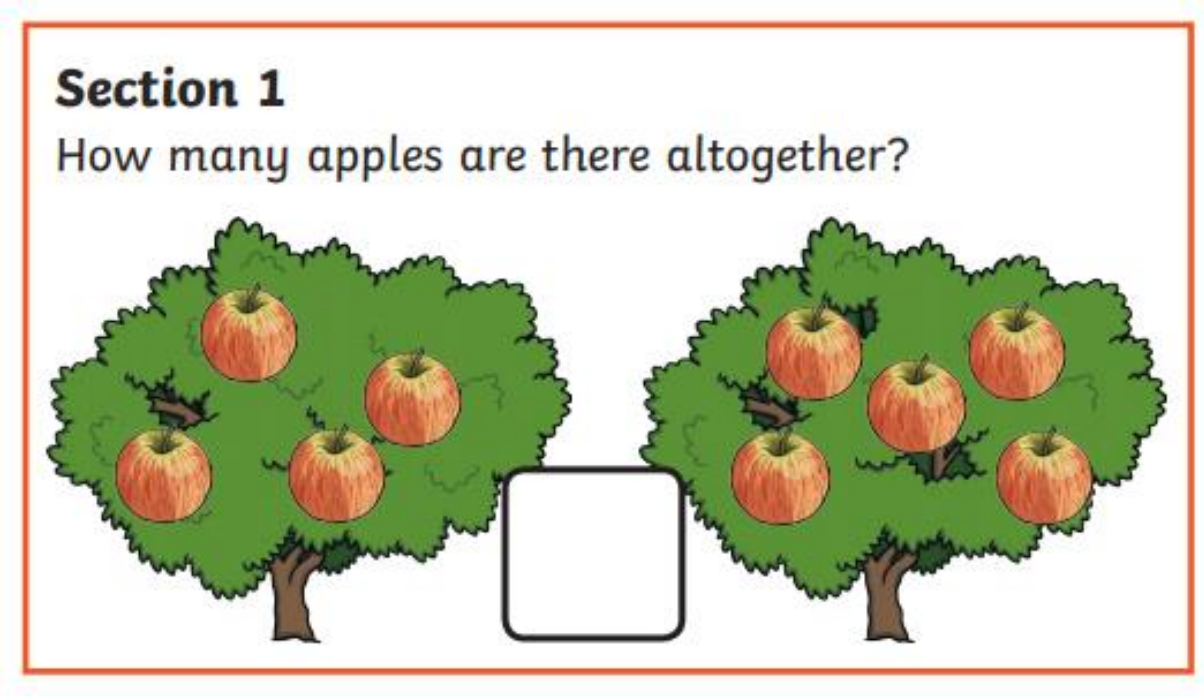

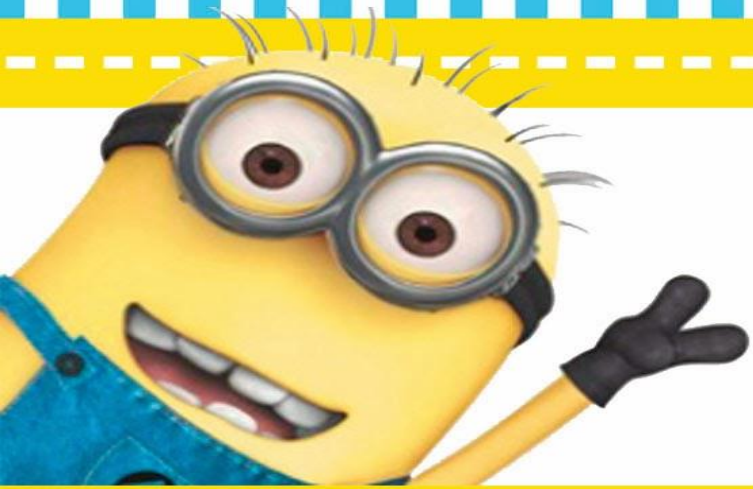

Today we will Learn about
Whole, halves and quarters.

Play the Half/Quarter Video

https://www.youtube.com/watch?v=ZLxbPQRIyjw

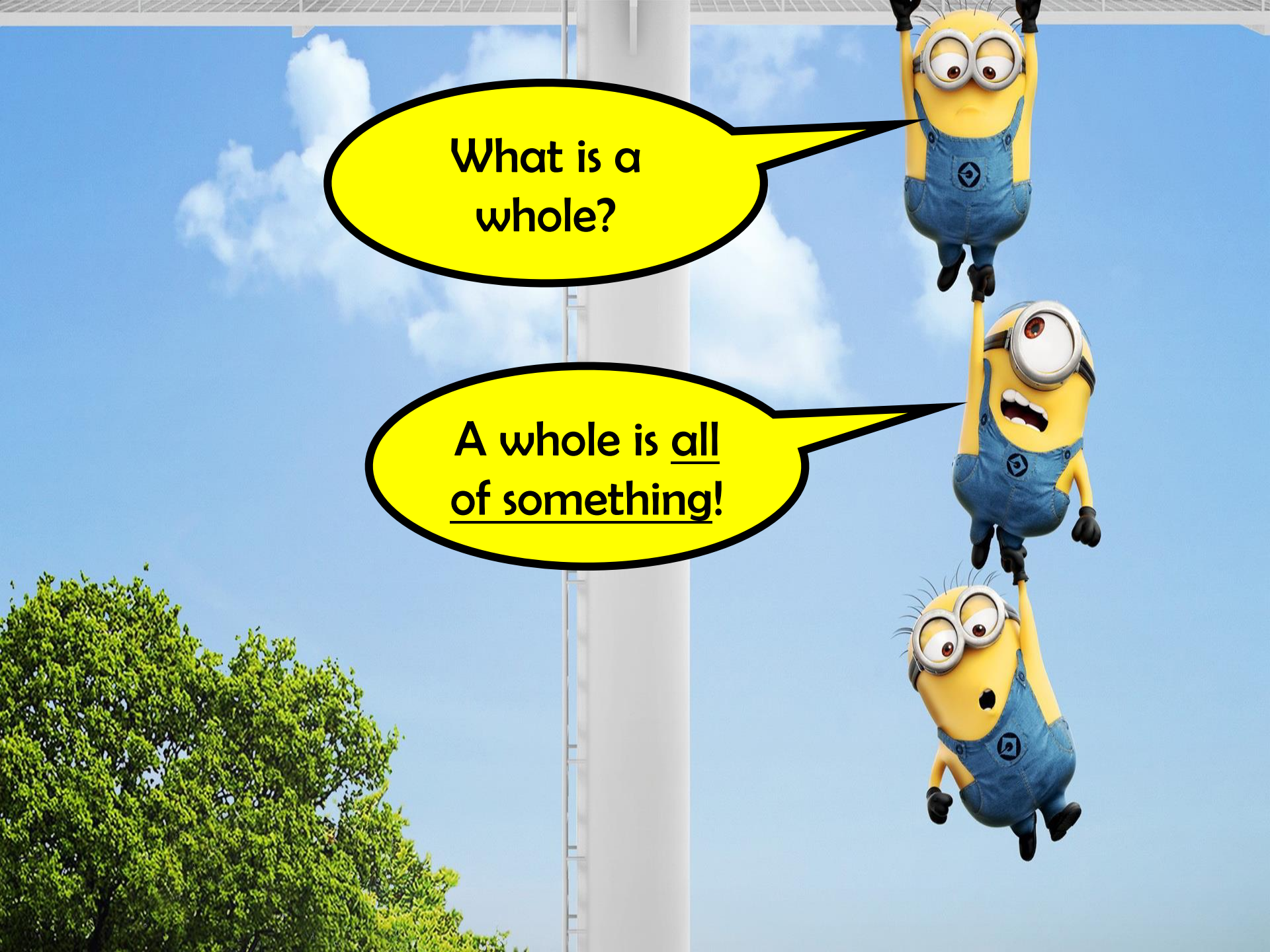
What is a whole?
A whole is all of something!

What is a Half?

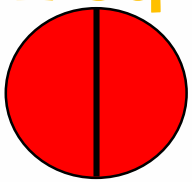

A half is 2 equal parts.

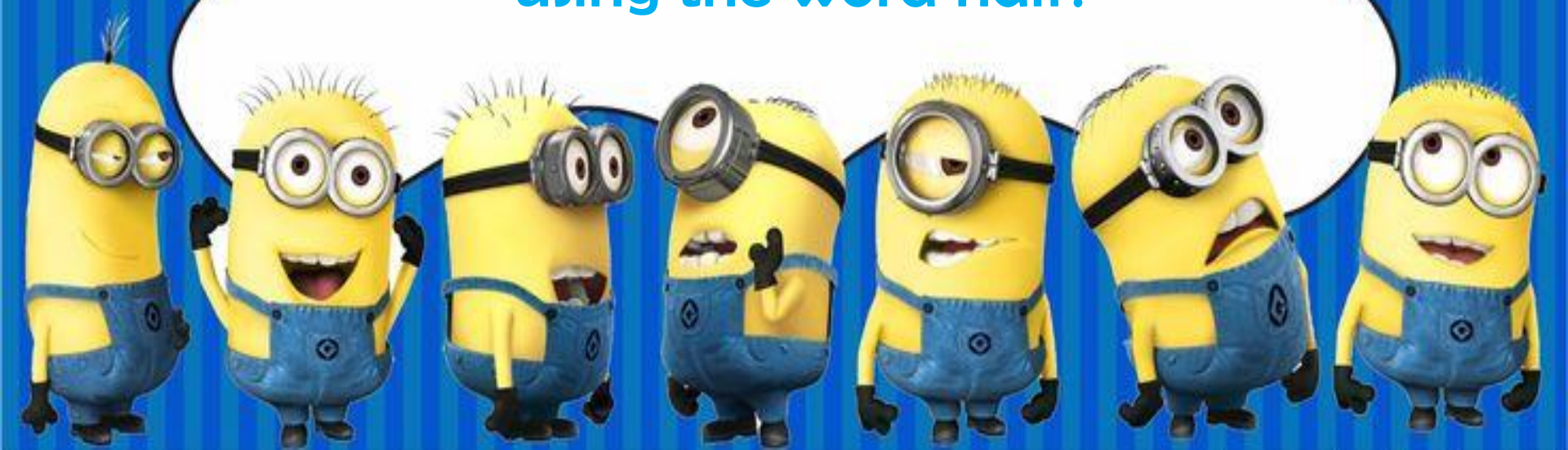

Can you give examples using the word half?

2 ½ parts make a whole object

½ + ½ = 1

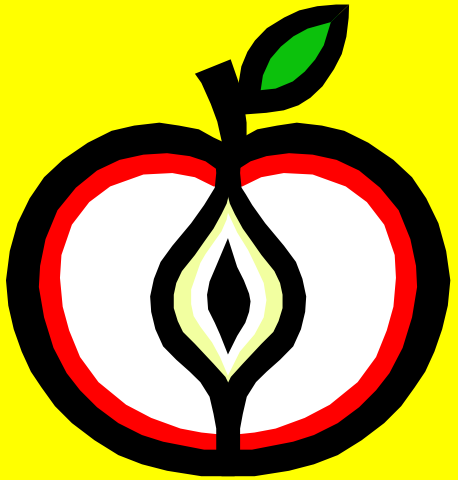

+

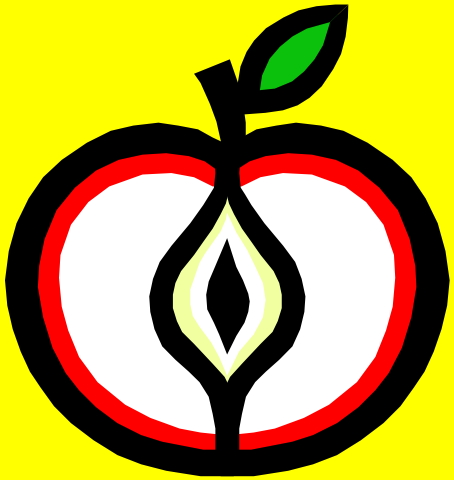

=

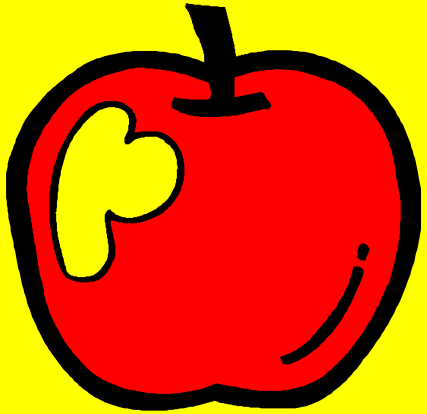

This is how a half looks like in written number form!

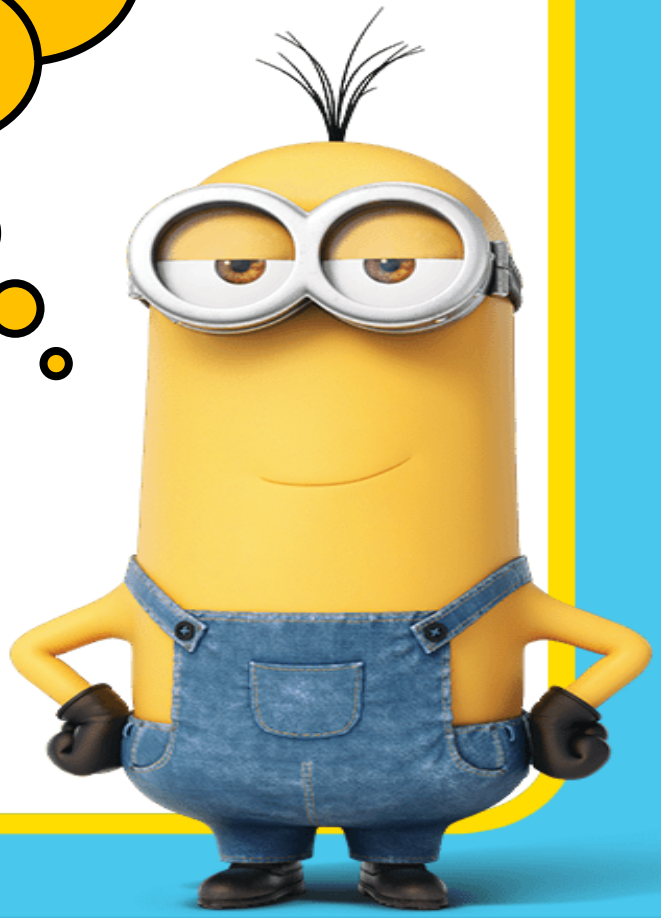

$$\frac{1}{2}$$

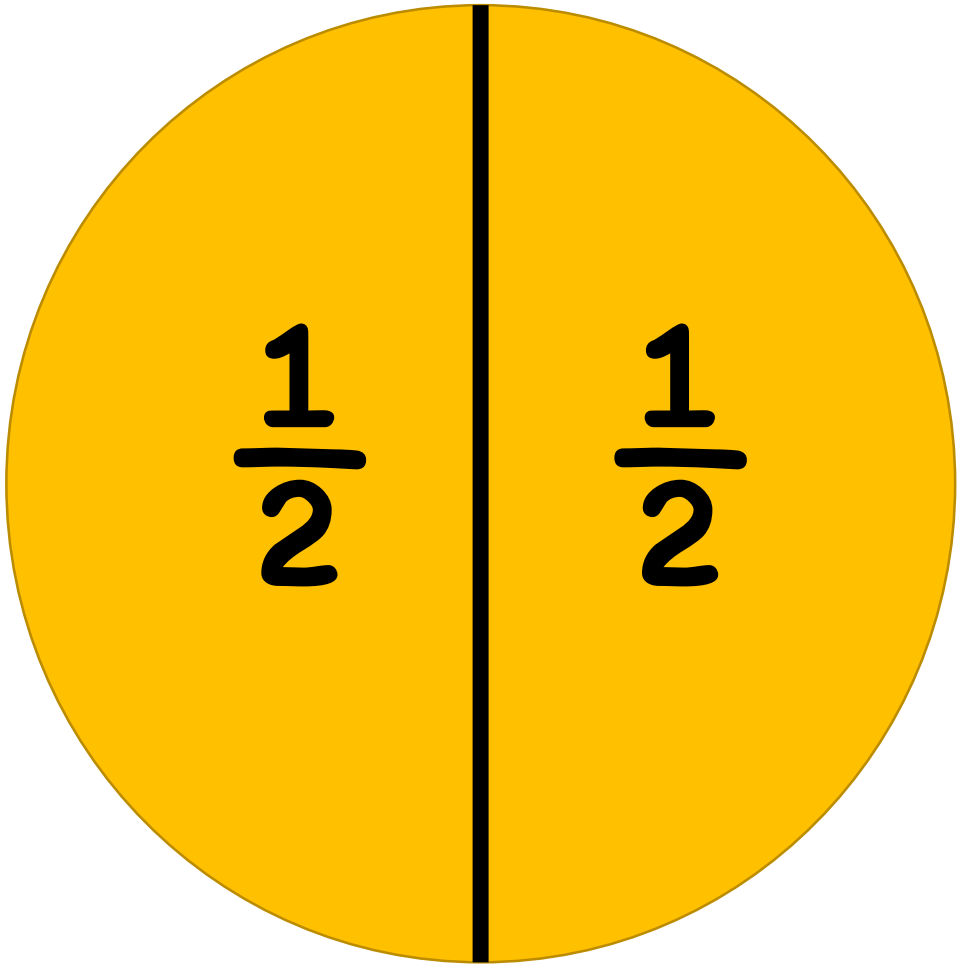
$\frac{1}{2}$
$\frac{1}{2}$

What shape is this?

Draw a line on this shape to half it and write ½ on each part.

How many parts does this shape have now?

Are they equal parts?

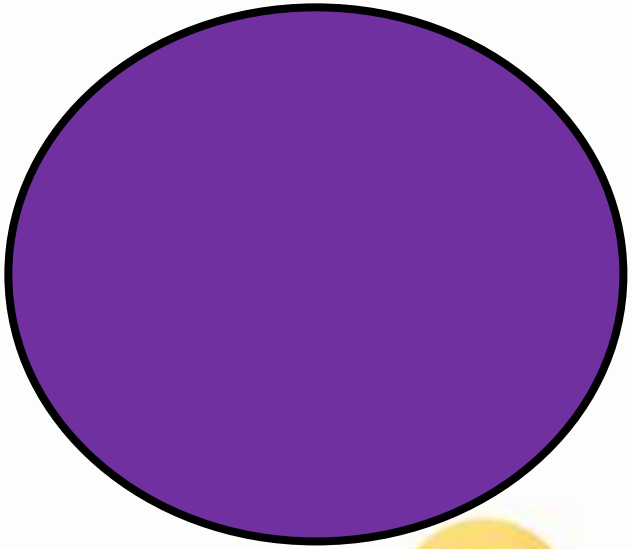

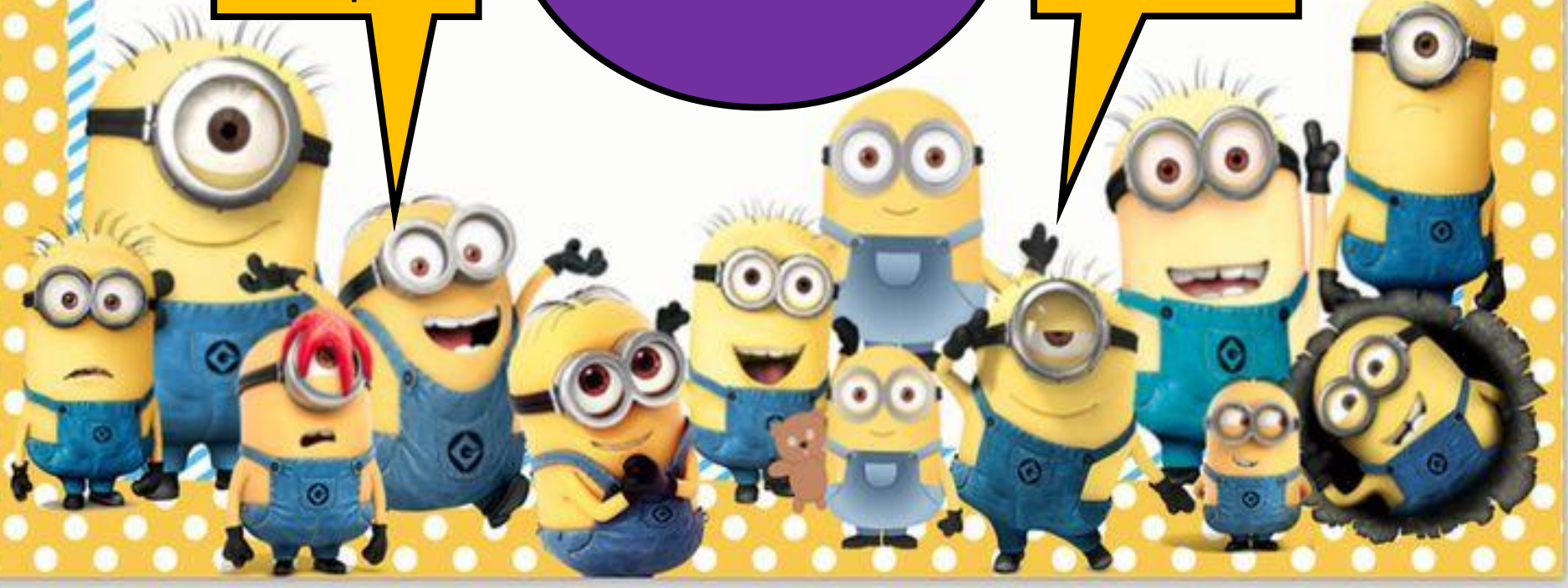

What shape is this?

How many parts does this shape have now?

Are they equal parts?

Draw a line on this shape to half it and write ½ on each part.

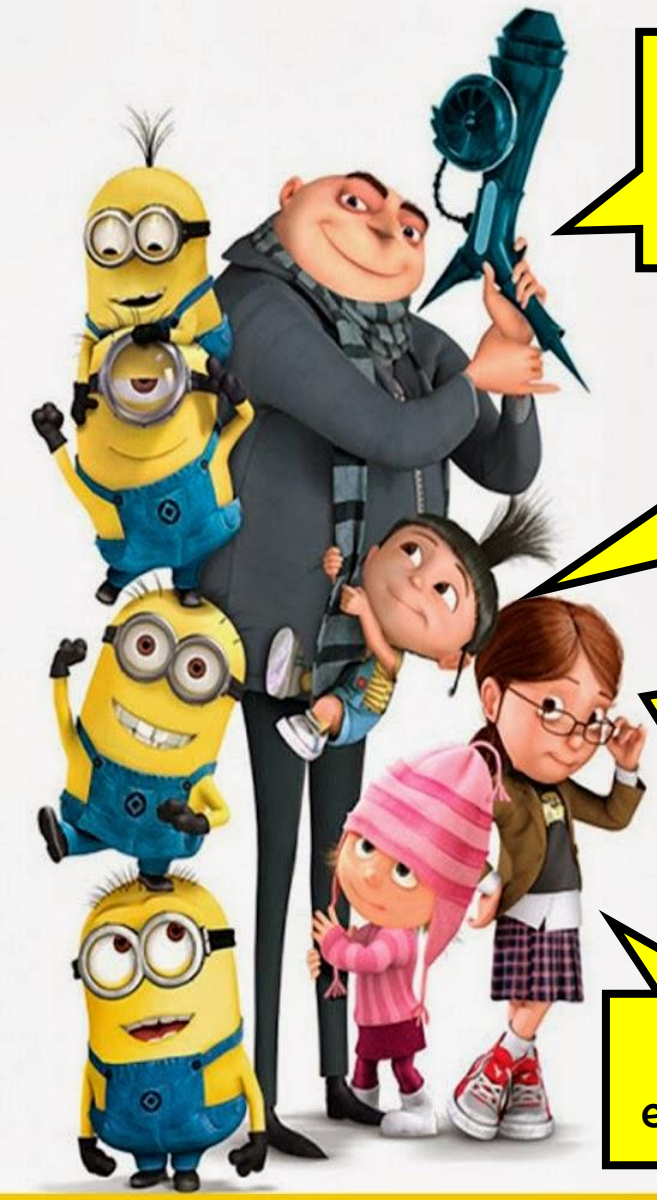

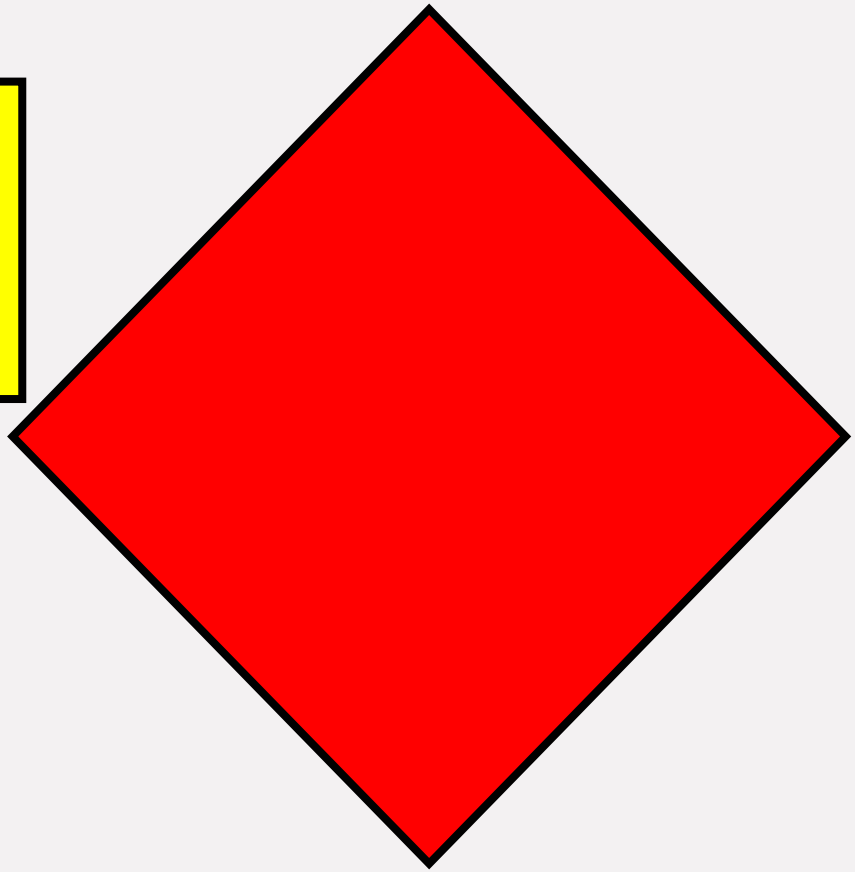

What shape is this?

Draw a line on this shape to half it and write ½ on each part.

How many parts does this shape have now?

Are they equal parts?

What is a Quarter?

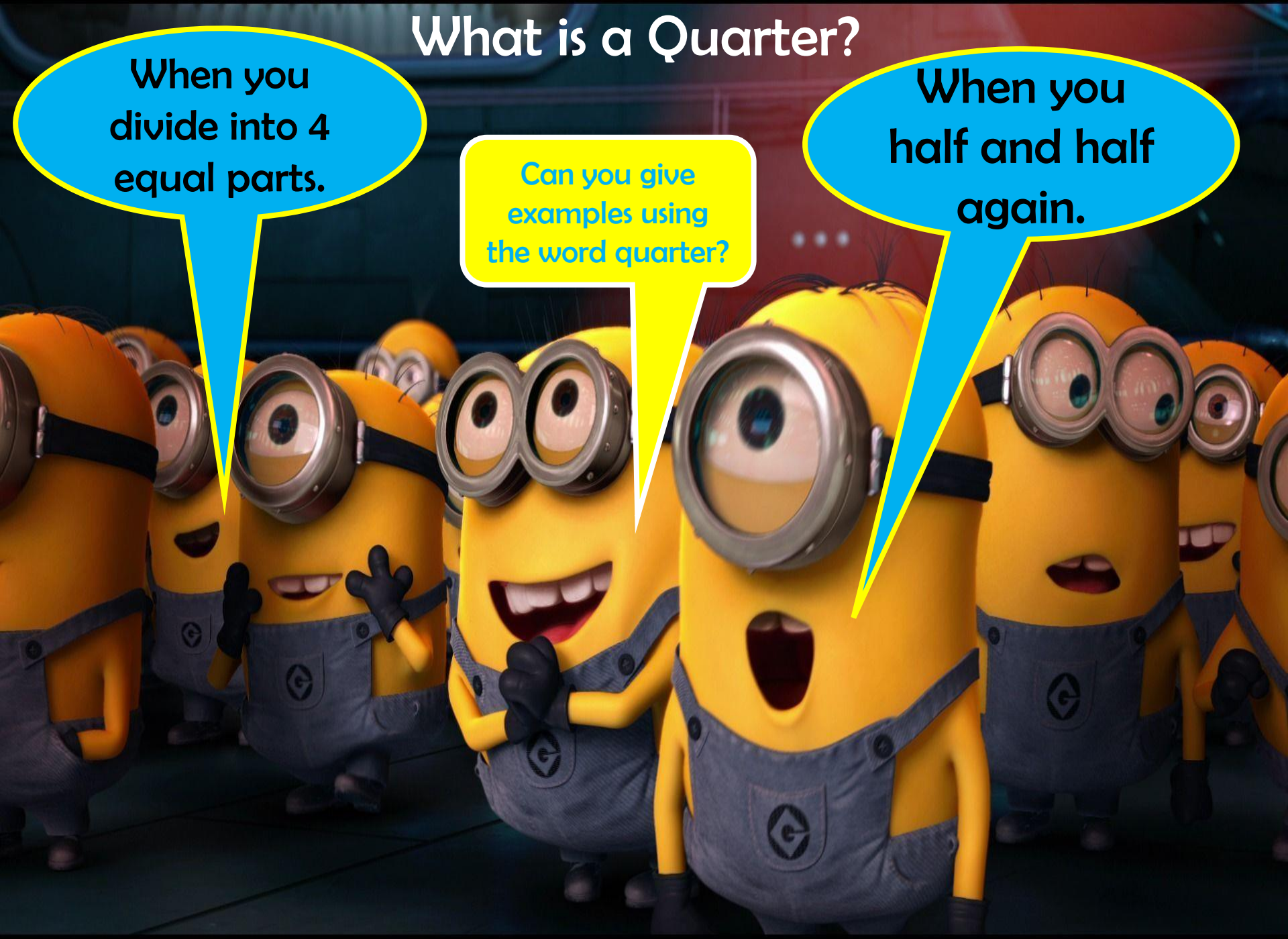

This is how a quarter looks like in written number form!

$$\frac{1}{4}$$

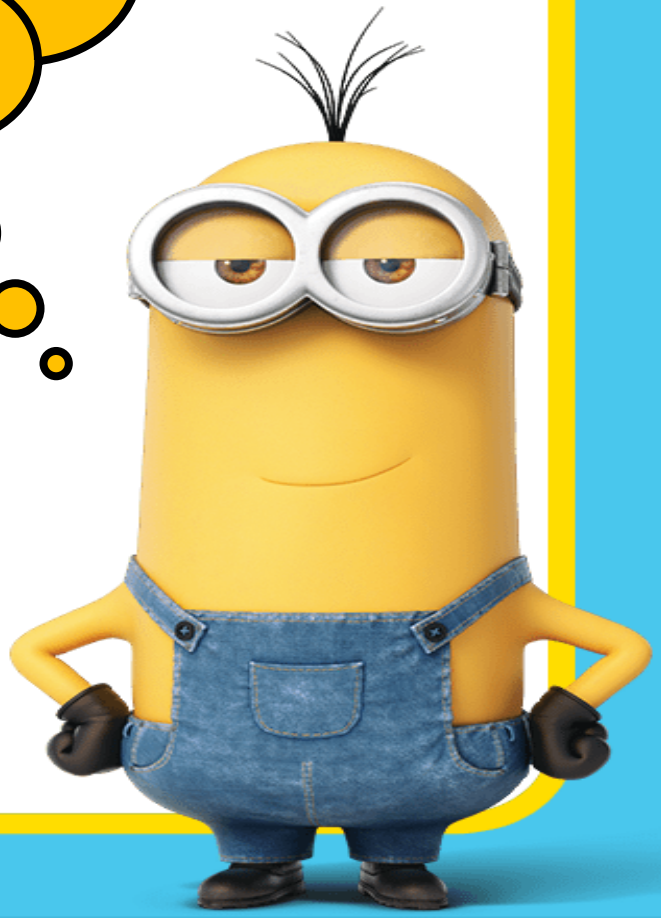

How many lines do you draw to make a shape into a quarter?

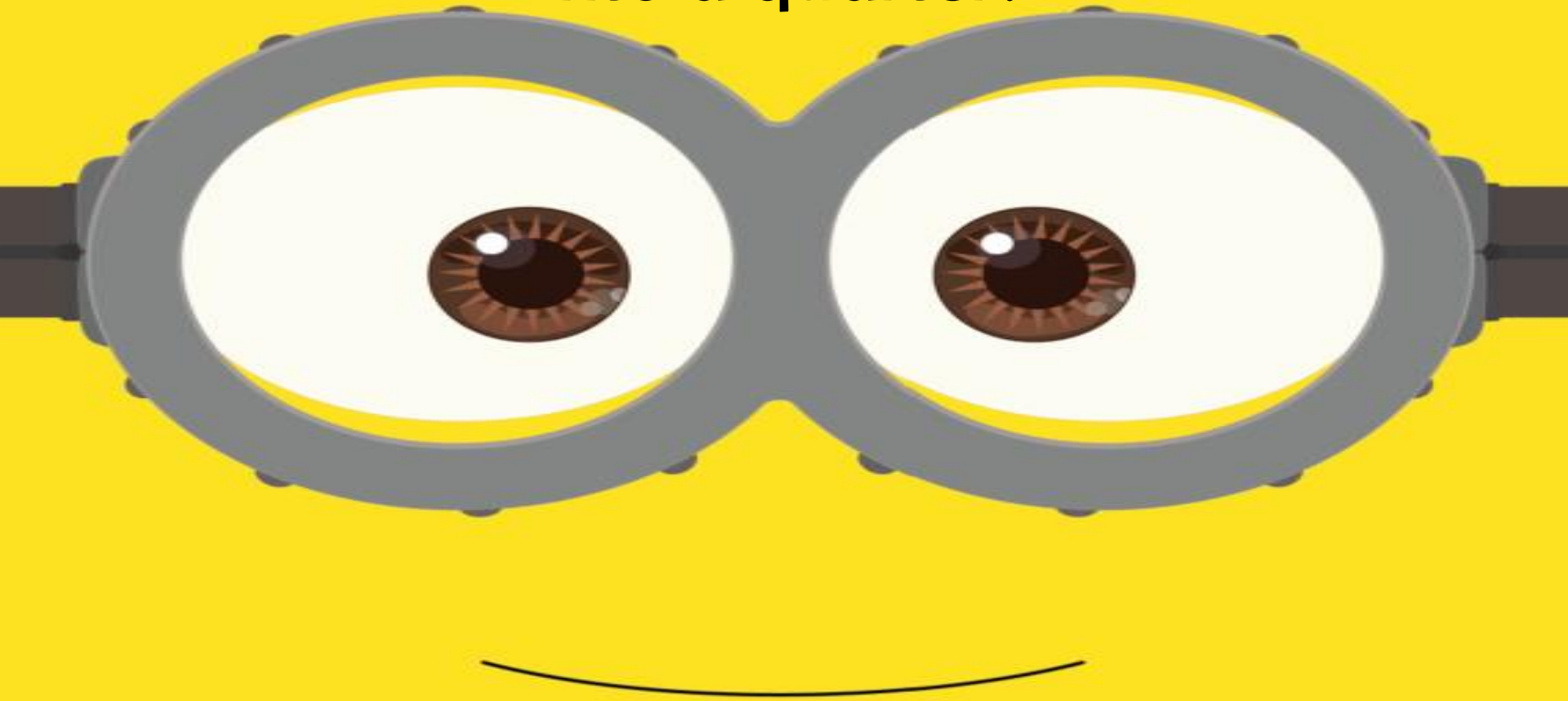

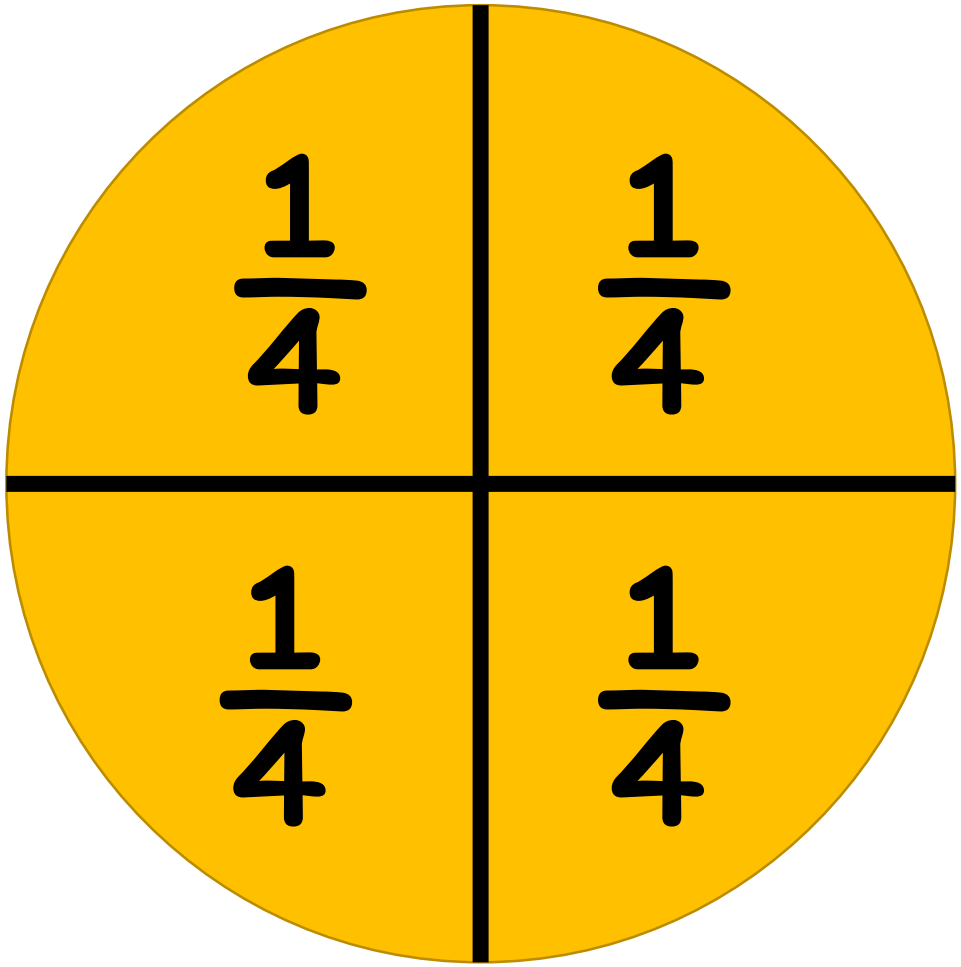
1/4
1/4
1/4
1/4

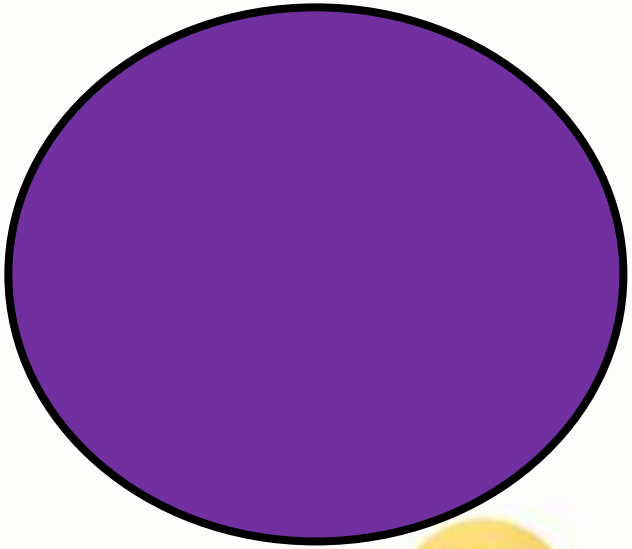

What shape is this?

Draw a line to show a quarter and write ¼ on each part.

Are they equal parts?

How many parts does this shape have now?

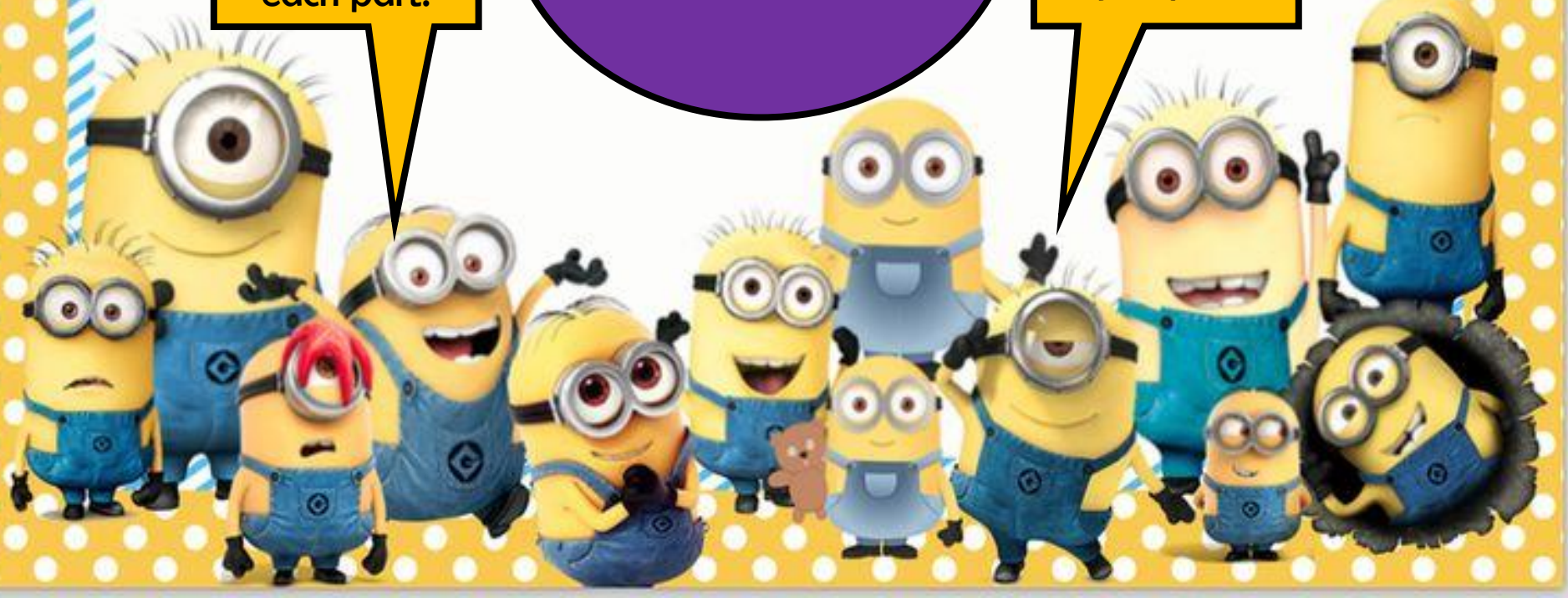

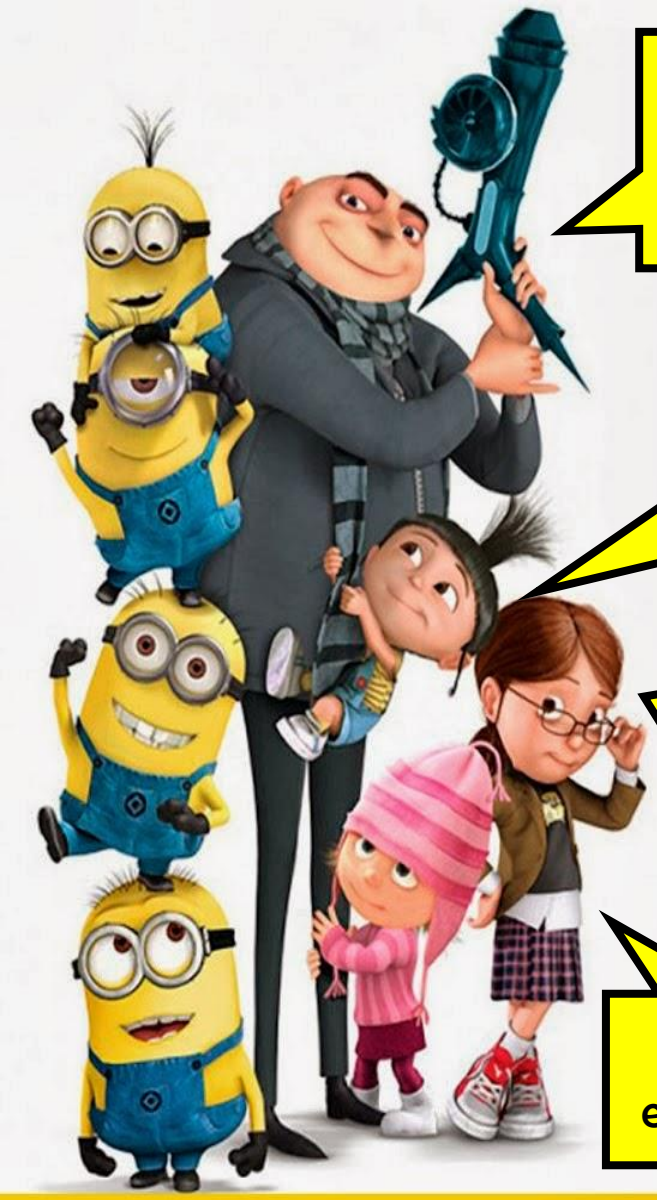

What shape is this?

How many parts does this shape have now?

Are they equal parts?

Draw a line to show a quarter and write ½ on each part.

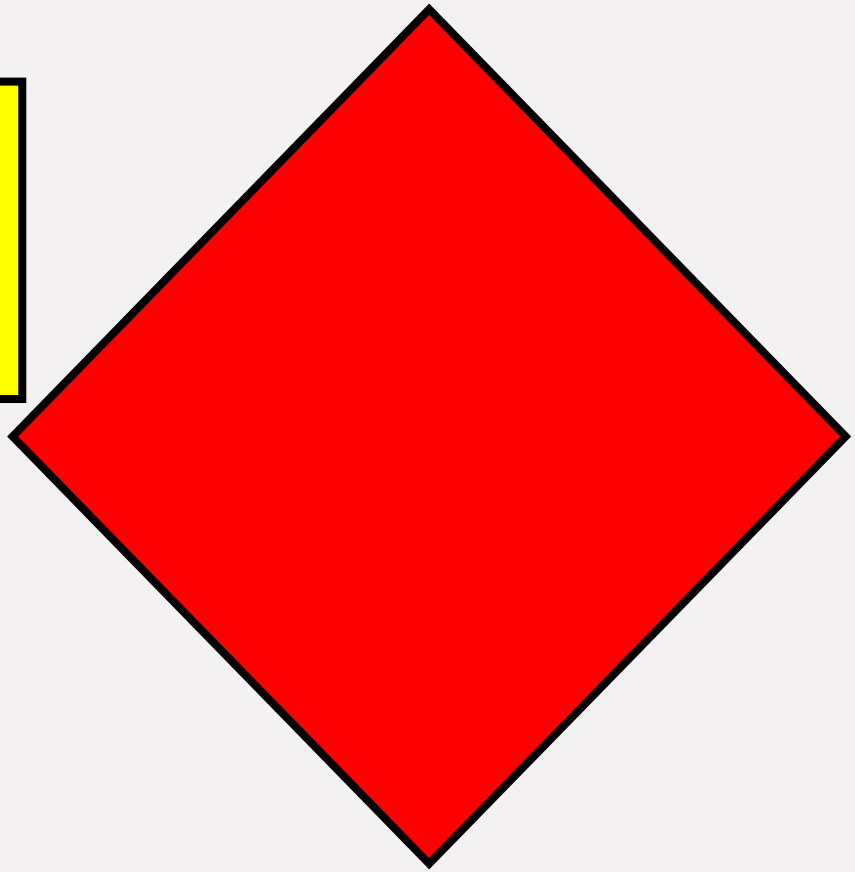

What shape is this?

Draw a line to show a quarter and write ½ on each part.

How many parts does this shape have now?

Are they equal parts?

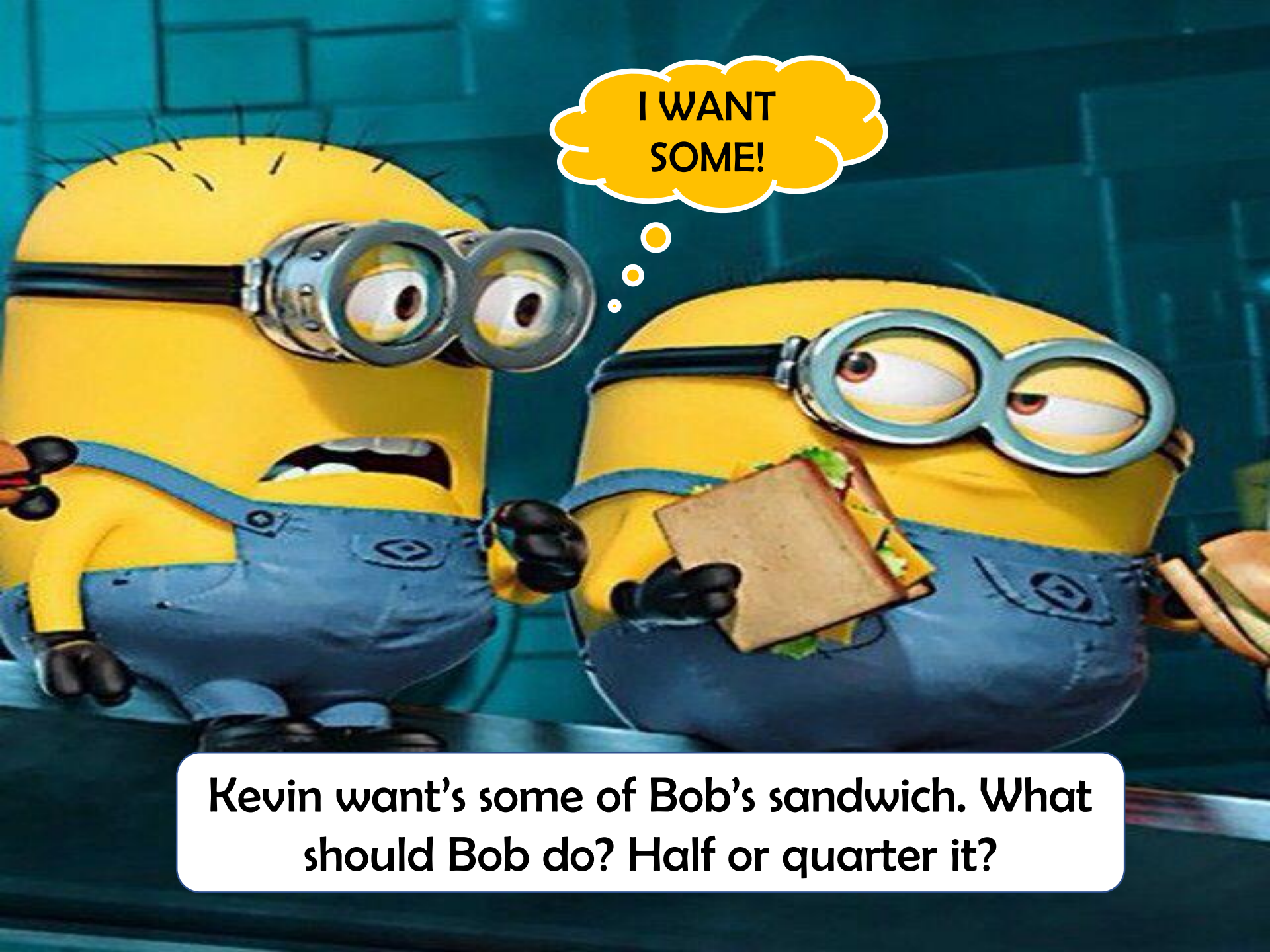

Kevin want's some of Bob's sandwich. What should Bob do? Half or quarter it?

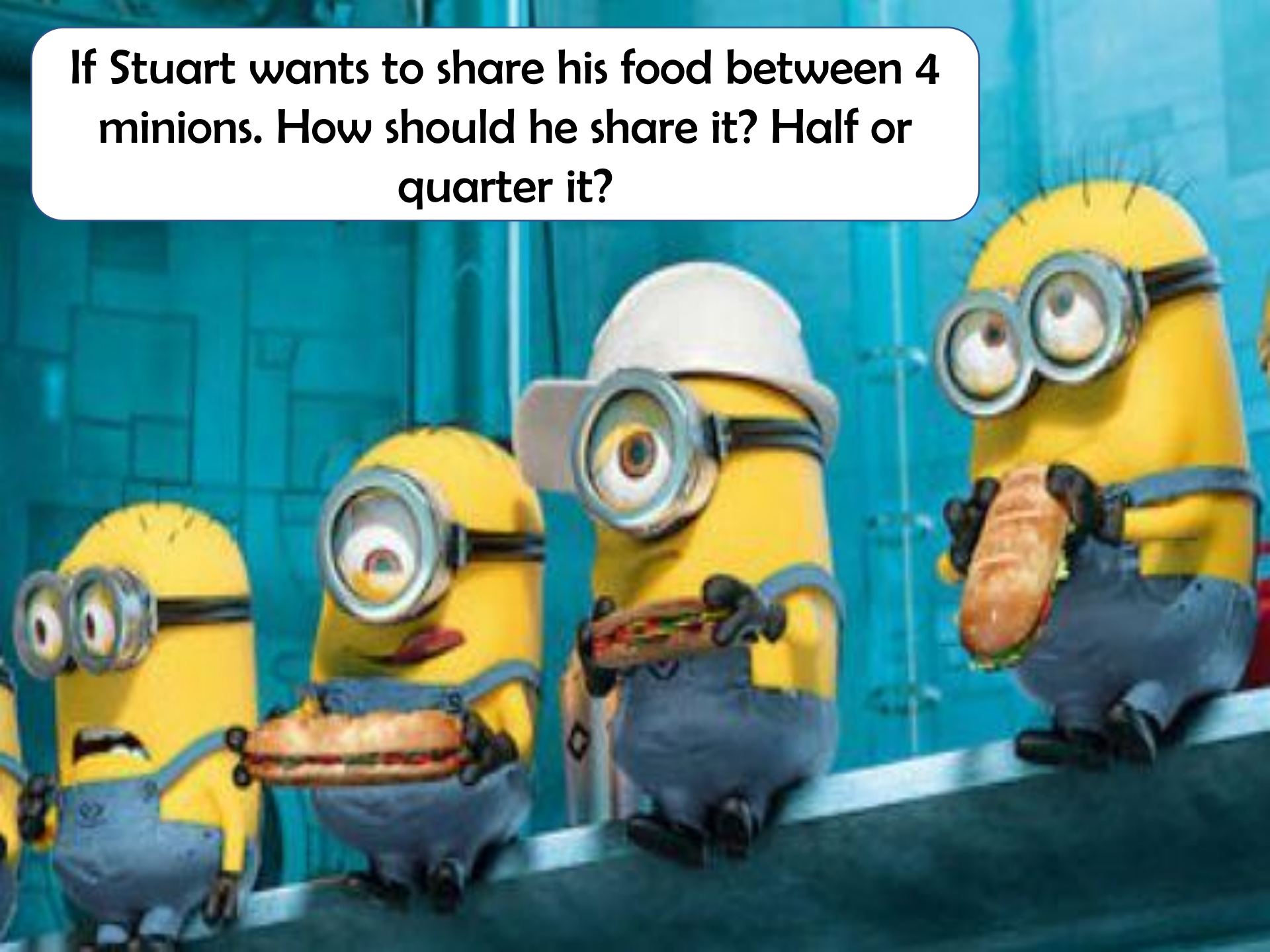

If Stuart wants to share his food between 4 minions. How should he share it? Half or quarter it?

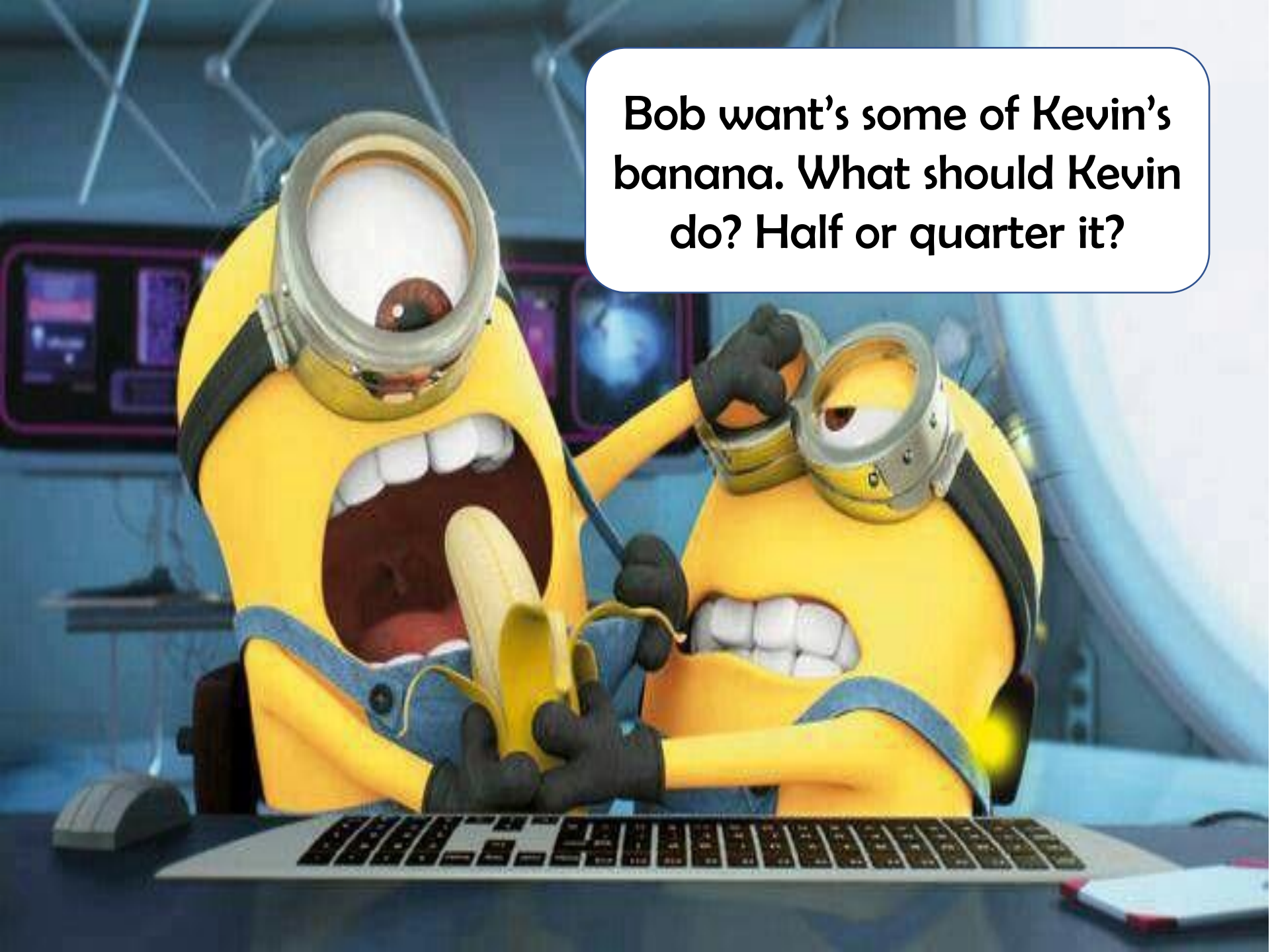
Bob want's some of Kevin's banana. What should Kevin do? Half or quarter it?